Changing Times

Use the information to fill out the missing boxes in this table – the first one has been done for you.

Time with Roman Numerals	Digital time	AM/PM	24 hr clock
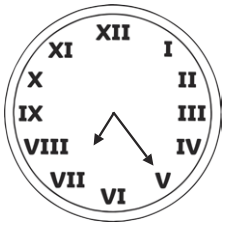	07.25	AM/PM	19.25
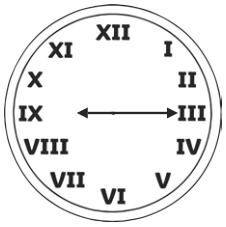		AM/PM	
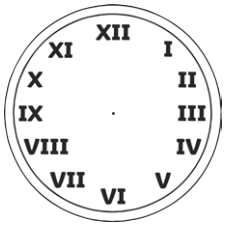	10.25	AM/PM	
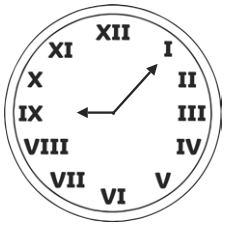		AM/PM	21.05
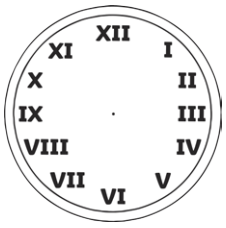	08.40	AM/PM	
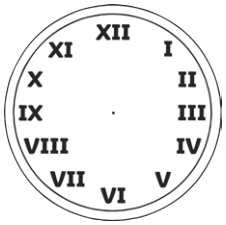		Noon	
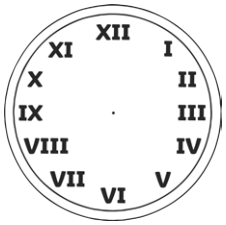		Midnight	

Changing Times **Answers**

Use the information to fill out the missing boxes in this table – the first one has been done for you.

Time with Roman Numerals	Digital time	AM/PM	24 hr clock
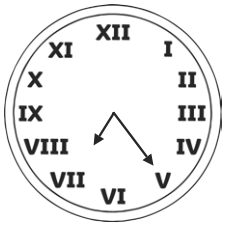	07.25	AM/PM	19.25
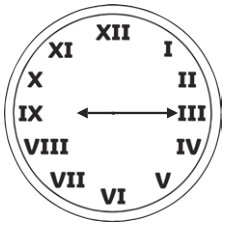	09.15	AM/PM	09.15
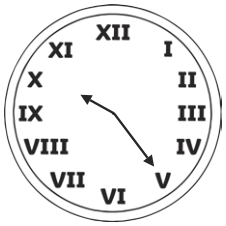	10.25	AM/PM	10.25
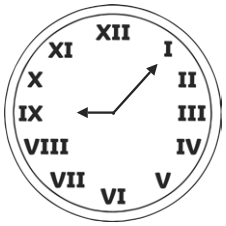	09.05	AM/PM	21.05
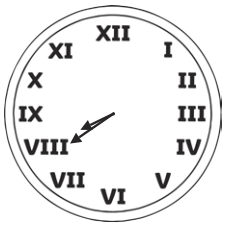	08.40	AM/PM	20.40
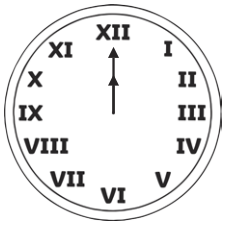	12.00	Noon	12.00
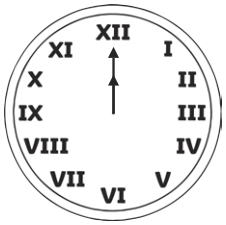	12.00	Midnight	00.00